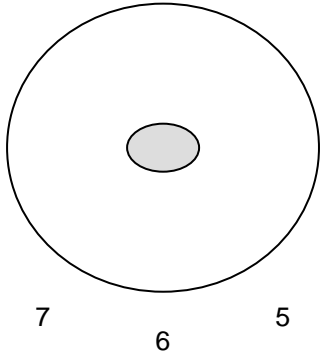


# Test Your Vocabulary Skills

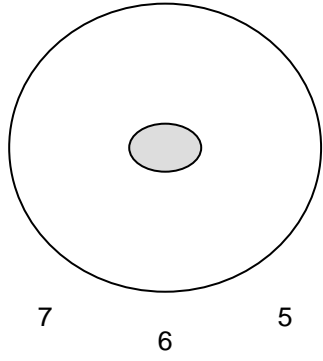
What's the Time? 1 – Draw the Hands on the Clocks

**A)**



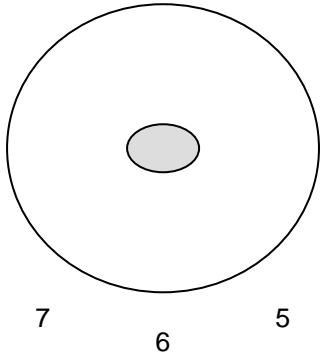
QUARTER PAST ELEVEN

**B)**



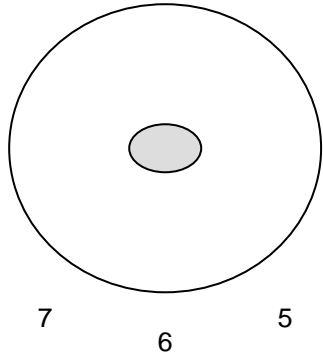
HALF PAST SEVEN

**C)**



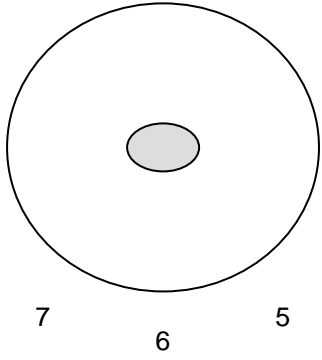
THREE O'CLOCK

**D)**



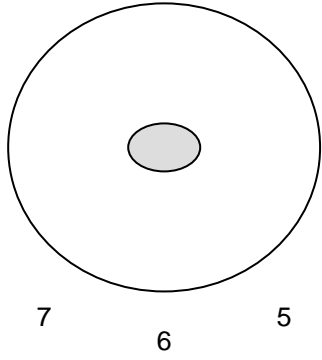
FIVE TO SIX

**E)**



TWENTY TO NINE

**F)**

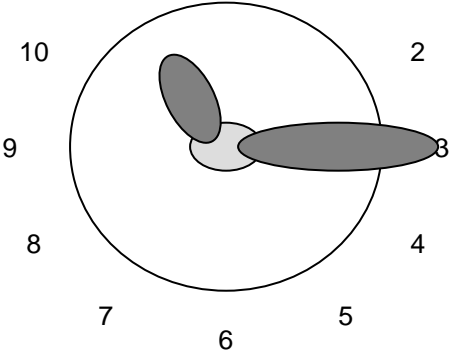


TWO THIRTY

# Test Your Vocabulary Skills

What's the Time? 1 – Draw the Hands on the Clocks

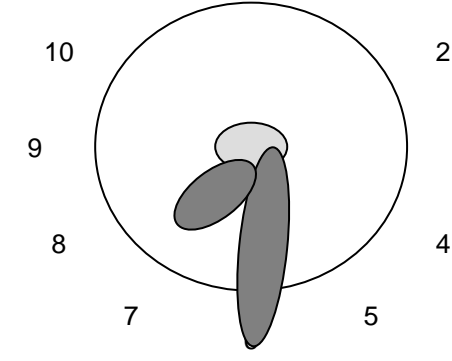
**A)**



A circular clock face with numbers 1 through 12. The hour hand is positioned between 11 and 12, closer to 11. The minute hand is positioned at 3.

QUARTER PAST ELEVEN

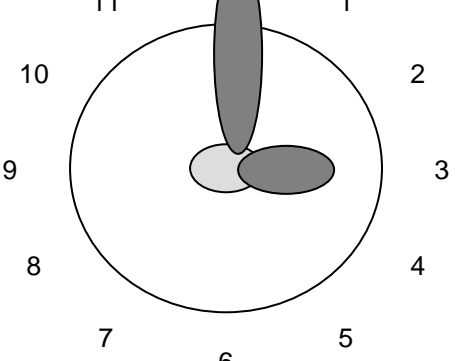
**B)**



A circular clock face with numbers 1 through 12. The hour hand is positioned between 7 and 8, closer to 7. The minute hand is positioned at 6.

HALF PAST SEVEN

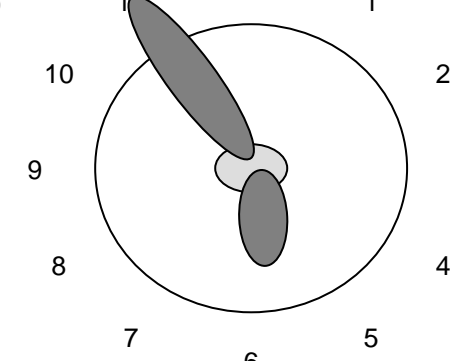
**C)**



A circular clock face with numbers 1 through 12. The hour hand is positioned at 3. The minute hand is positioned at 12.

THREE O'CLOCK

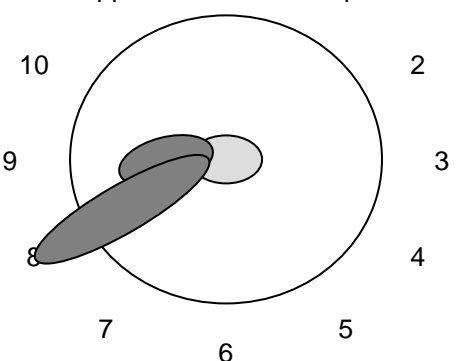
**D)**



A circular clock face with numbers 1 through 12. The hour hand is positioned between 5 and 6, closer to 6. The minute hand is positioned at 11.

FIVE TO SIX

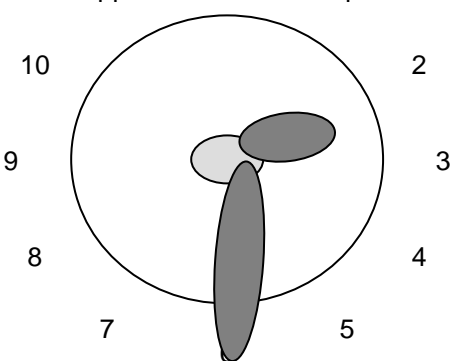
**E)**



A circular clock face with numbers 1 through 12. The hour hand is positioned between 8 and 9, closer to 9. The minute hand is positioned at 8.

TWENTY TO NINE

**F)**



A circular clock face with numbers 1 through 12. The hour hand is positioned between 2 and 3, closer to 2. The minute hand is positioned at 6.

TWO THIRTY